May 2017

Total No. of Questions : 8]

SEAT No. :

P3585

[Total No. of Pages : 5

[5152]-509
S.E. (Civil) (Semester - II)
STRUCTURAL ANALYSIS - I
(2015 Pattern)

Time : 2 Hours] *[Max. Marks : 50*

Instructions to the candidates:

1) *Answer Q.1 or Q.2, Q.3 or Q.4, Q.5 or Q.6, Q.7 or Q.8.*
2) *Neat diagrams must be drawn wherever necessary.*
3) *Figures to the right indicates full marks.*
4) *Assume suitable data, if necessary.*
5) *Use of electronic pocket calculator is allowed.*

Q1)

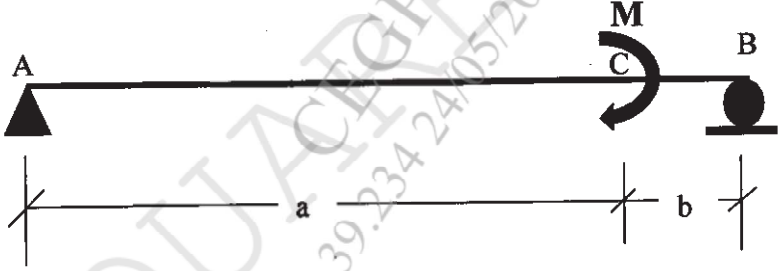

a) Derive equation to determine slope at 'A' by Macaulay's method. 'El' is constant. [L=a+b] **[6]**

b)

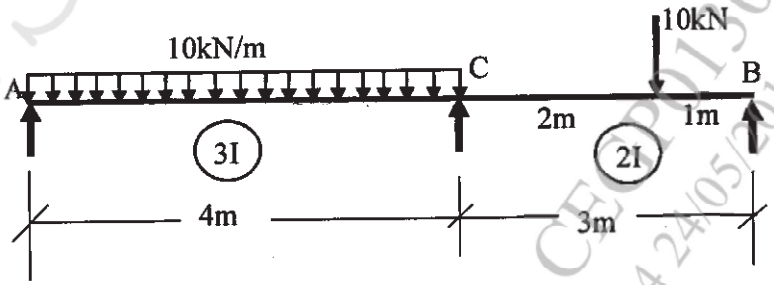

Analyze the continuous beam shown below by Clapeyron's theorem**[6]**

P.T.O.

SETSQUARE ACADEMY CEGP013091 14.141.39.234 24/05/2017 09:41:54 SERVER36

Q2)

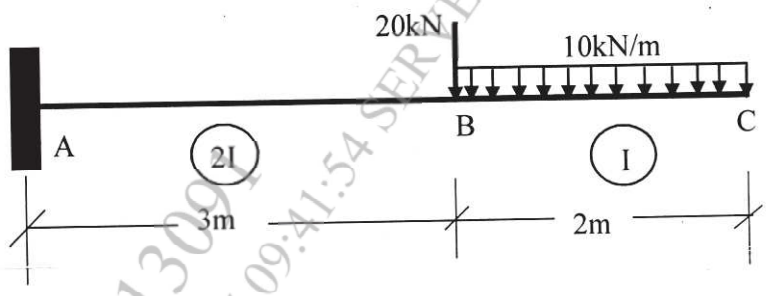

a) Find slope and deflection at point 'B' for cantilever beam by conjugate beam method **[6]**

b)

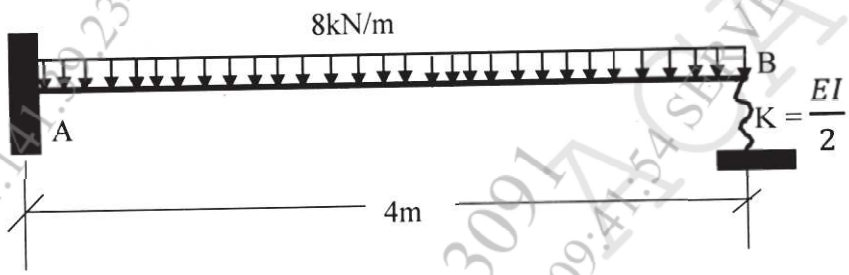

Analyze the beam by Castigliano's second theorem **[6]**

Q3)

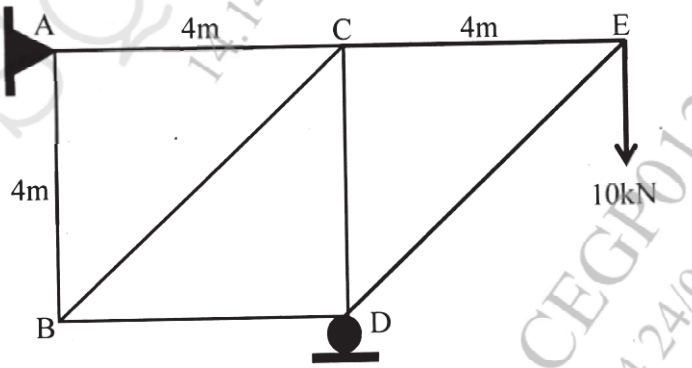

a) A pin jointed truss as shown below is loaded by a vertical load of 104kN. Find the vertical deflection of joint 'E'. The axial flexibility of all members is 0.3mm/kN. **[6]**

b)

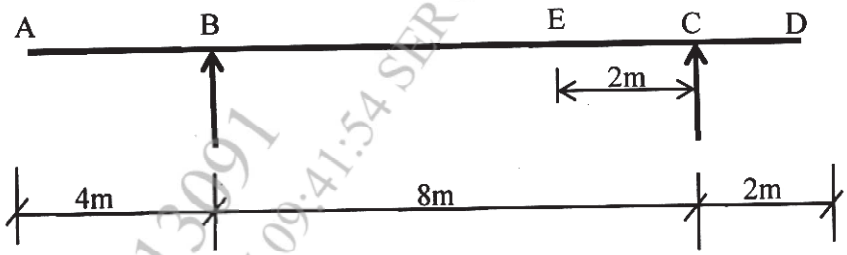

A beam shown below is subjected to a uniformly distributed load of 100 kN/m which may occupy any position of girder ABCD. Calculate

maximum positive shear force and bending moment at 'E'. **[6]**

Q4)

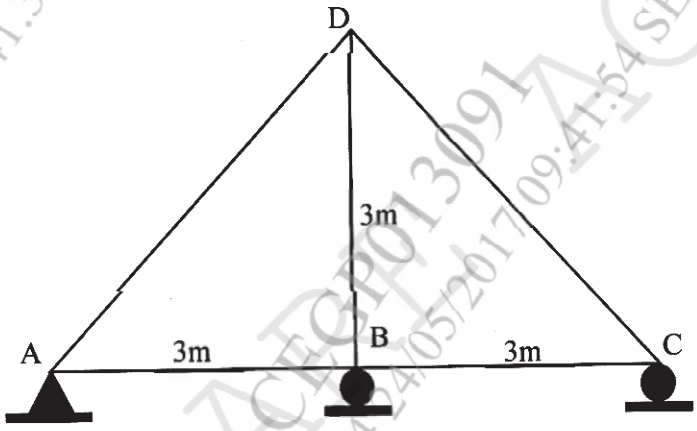

a) Analyze the truss as shown below, if support 'B' sinks by 2mm $A=400mm^2$, $E=2x10^5MPa$. **[6]**

b)

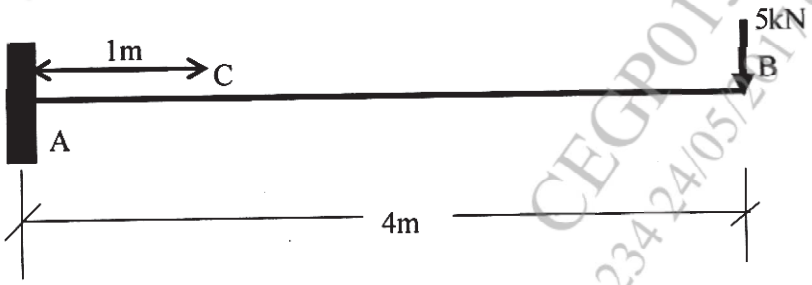

For the cantilever beam shown below, calculate reactions at fixed end and shear force and bending moment at 'C' by influence line diagram method. Also draw influence line diagrams **[6]**

SETSQUARE ACADEMY
CEGP013091
14.141.39.234 24/05/2017 09:41:54 SERVER36

Q5)

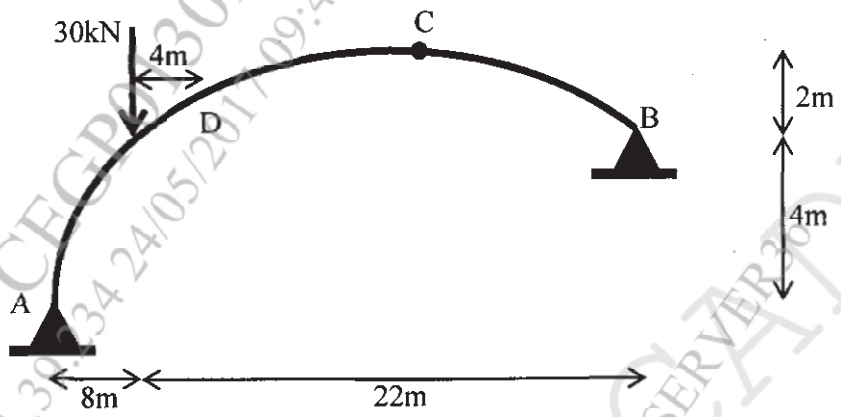

A three hinged parabolic arch is loaded and supported as shown in figure below. Determine **[13]**

a) Support reactions

b) Normal thrust and radial shear at a distance of 12m from support 'A'.

Q6) Prove $H = \dfrac{\int M y d_s}{\int y^2 d_s}$ and determine horizontal thrust for concentrated load 'W' at crown of two hinged parabolic arch. **[13]**

Q7)

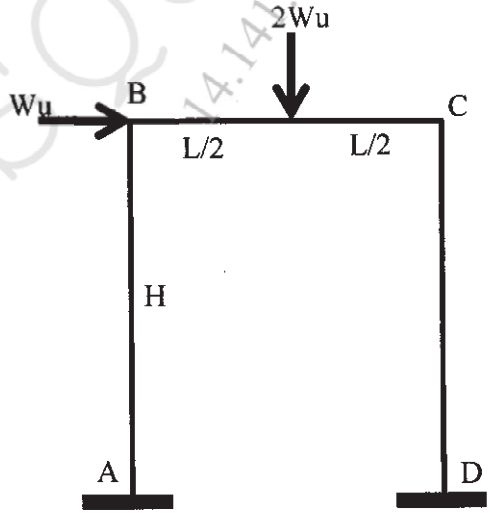

a) For the portal frame shown below draw various mechanisms possible. **[4]**

b)

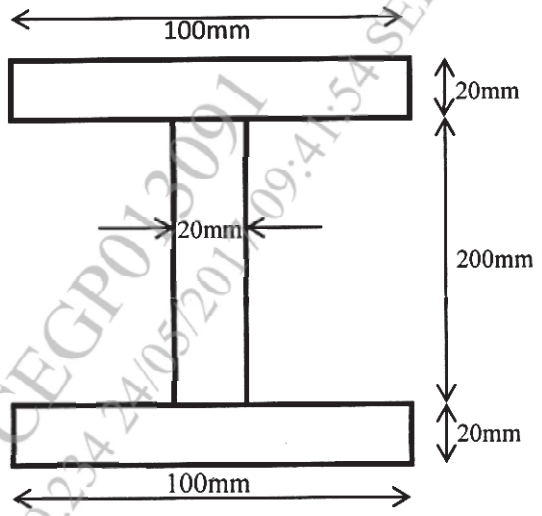

For the cross section of the beam shown below find the shape factor and plastic moment if permissible stress in compression and tension is 250MPa. **[9]**

Q8)

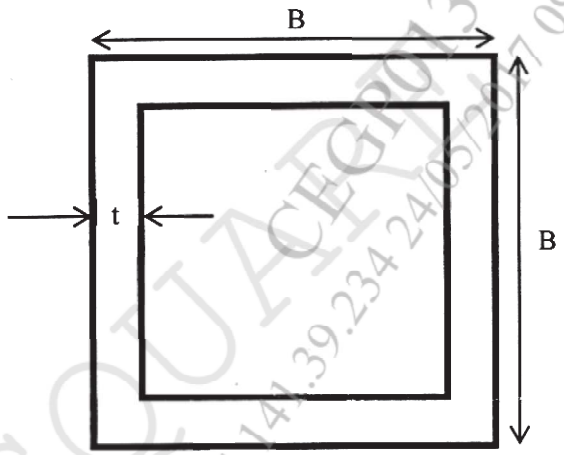

a) For the cross section shown below, find the shape factor **[9]**

b) Write a note on elastic-plastic bending **[4]**

SETSQUARE ACADEMY
CEGP013091 14.141.39.234 24/05/2017 09:41:54 SERVER36